Quiz 3: Coursework

The Training Process

Please enter your name: *

HM

The dataset

Let us consider the following corpus

Raw Corpus

$\mathcal{D}_1 =$ Neural Networks are awesome

$\mathcal{D}_2 =$ LSTMs are Sequential Neural Networks

$\mathcal{D}_3 =$ Attention Models are awesome

The word2idx dictionary associated with the Raw Corpus is the following dictionary:

```
Word2idx = {      Neural      : 1,
                  Networks    : 2,
                  are         : 3,
                  awesome     : 4,
                  LSTMs       : 5,
                  Sequential  : 6,
                  Attention   : 7,
                  Models      : 8  }
```

We consider the positive batch and the negative batch discussed in the previous quiz

$\mathcal{D}_2 =$ LSTMs are Sequential Neural Networks

5 3 6 1 2

Positive Batch

(6, 5)	→	1
(6, 3)	→	1
(6, 1)	→	1
(6, 2)	→	1

$\mathcal{D}_2 =$ LSTMs are Attention Neural Networks

5 3 7 1 2

Negative Batch

(7, 5)	→	0
(7, 3)	→	0
(7, 1)	→	0
(7, 2)	→	0

The Forward Propagation

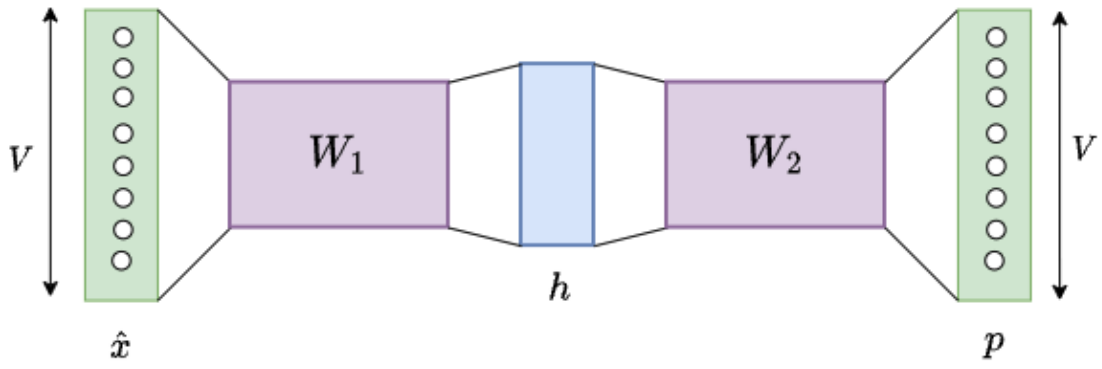

The following figure represents the Forward propagation. The objective is to predict the context words from the center word. We have the following hyperparameters: V=8, D=3

x_hat in the previous figure represents the one hot vector associated with an index x in {1, ..., V} representing a center word

The equations involved in the Forward propagation are summarized as follows:

A first linear transformation maps $\hat{x}$ to the D-dimensional vector h as follows:

$$h = W_1^T \hat{x}$$

A second transformation maps the hidden vector h to the V-dimensional vector $p = (p_1, \ldots, p_V)$ as follows:

$$p = \sigma\left(W_2^T h\right) \quad \text{where } \sigma \text{ is the sigmoid activation function.}$$

Which classification problem are we dealing with ? 1 point

- A single binary classification problem
- A multiclass classification problem
- Several binary classification problems

Let us consider o in {1, ..., V}. What is the interpretation of p_o (the o-th dimension of the output vector p) ? 1 point

- (●) The probability that the word of index o is in the context of the center word x
- ( ) The probability that the couple (x, o) is a fake couple.

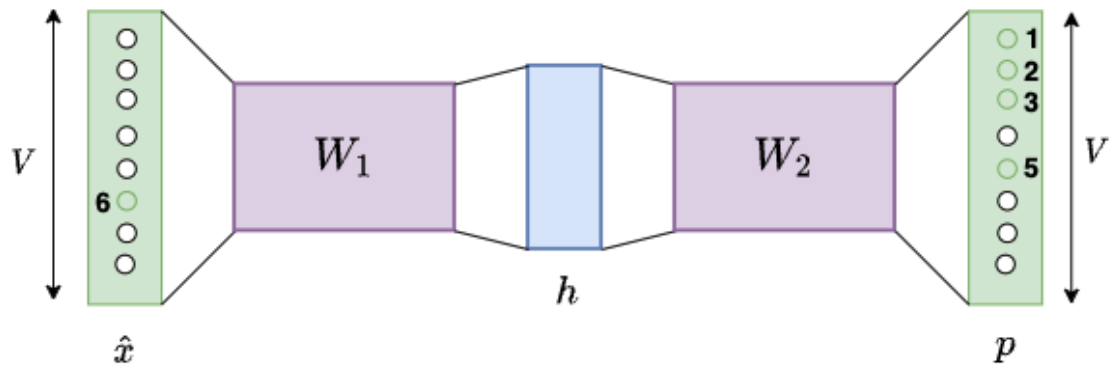

Let us consider the positive batch. From the true center word 6 we compute p_1, p_2, p_3 and p_5.

What is p_5 ? 1 point

- ( ) The probability that the word "Neural" is in the context of "Sequential" ?
- (●) The probability that the word "LSTMs" is in the context of "Sequential" ?
- ( ) The probability that the word "Sequential" is in the context of "Neural" ?

What is the loss function associated with a binary classification problem ? 1 point

- ○ The categorical cross entropy
- ◉ The binary cross entropy

Here is the loss function associated with the positive batch. What are the elements of W_1 and W_2 which are involved in this expression ? 1 point

$$J_+ = -\frac{1}{4} \sum_{k \in \{1,2,3,5\}} \log(\sigma(W_1[6]^T W_2[k]))$$

- ◉ The 6-th row of W_1 and the columns 1, 2, 3 and 5 of W_2
- ○ The 6-th column of W_1 and the rows 1, 2, 3 and 5 of W_2
- ○ All the rows and columns of W_1 and W_2

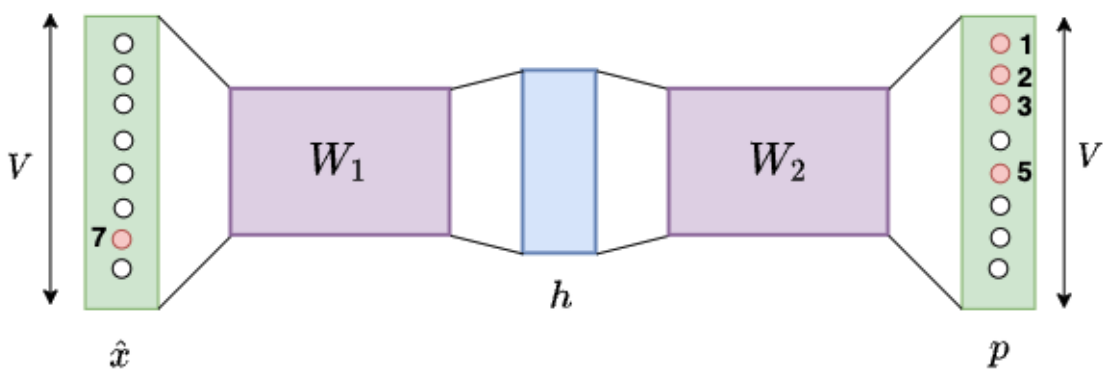

Let us consider the negative batch. From the fake center word 7 we compute p_1, p_2, p_3 and p_5.

What is p_5 ? 1 point

- ○ The probability that the word "Neural" is in the context of "Attention" ?
- ○ The probability that the word "LSTMs" is in the context of "Sequential" ?
- ◉ The probability that the word "LSTMs" is in the context of "Attention" ?

Here is the loss function associated with the negative batch. What are the elements of W_1 and W_2 which are involved in this expression ? 1 point

$$J_- = -\frac{1}{4} \sum_{k \in \{1,2,3,5\}} \log(1 - \sigma(W_1[7]^T W_2[k]))$$

- ◉ The row 7 of the matrix W_1 and the columns 1, 2, 3, 5 of the matrix W_2
- ○ The column 7 of the matrix W_1 and the rows 1, 2, 3, 5 of the matrix W_2
- ○ All the rows and columns in W_1, W_2

The Backward Propagation For the positive batch

We have the following expressions of the gradients:

$$\nabla_{W_1[6]} \left(\log(\sigma(W_1[6]^T W_2[k]))\right) = \left(1 - \sigma(W_1[6]^T W_2[k])\right) W_2[k]$$
$$\nabla_{W_2[k]} \left(\log(\sigma(W_1[6]^T W_2[k]))\right) = \left(1 - \sigma(W_1[6]^T W_2[k])\right) W_1[6] \quad k \in \{1, 2, 3, 5\}$$

Which expression of the gradient is correct ? 1 point

(a) $\nabla_{W_1[6]} J_+ = \frac{1}{4} \sum_{k \in \{1,2,3,5\}} \left(\sigma(W_1[6]^T W_2[k]) - 1\right) W_2[k]$

(b) $\nabla_{W_1[6]} J_+ = -\frac{1}{4} \sum_{k \in \{1,2,3,5\}} \left(\sigma(W_1[6]^T W_2[k]) - 1\right) W_2[k]$

(c) $\nabla_{W_1[6]} J_+ = \sum_{k \in \{1,2,3,5\}} \left(\sigma(W_1[6]^T W_2[k]) - 1\right) W_2[k]$

- [x] (a)
- [ ] (b)
- [ ] (c)

We have the following update equations associated with the positive batch. What is the number of parameters updated ? 1 point

$$W_1[6] \leftarrow W_1[6] - \eta \nabla_{W_1[6]} J_+$$

$$W_2[k] \leftarrow W_2[k] - \eta \nabla_{W_2[k]} J_+ \quad k \in \{1, 2, 3, 5\}$$

- [x] 5*D
- [ ] 4*D
- [ ] 2*V*D

The Backward Propagation For the negative batch

We have the following expressions of the gradients:

$$\nabla_{W_1[7]} \left(\log(1-\sigma(W_1[7]^T W_2[k])\right) = -\sigma\left(W_1[7]^T W_2[k]\right) W_2[k]$$

$$\nabla_{W_2[k]} \left(\log(1-\sigma(W_1[7]^T W_2[k])\right) = -\sigma\left(W_1[7]^T W_2[k]\right) W_1[7] \quad k \in \{1,2,3,5\}$$

Which expression of the gradient is correct ? 1 point

(a) $$\nabla_{W_2[k]} J_- = \frac{1}{4} \sum_{k \in \{1,2,3,5\}} \left(\sigma(W_1[7]^T W_2[k]) - 1\right) W_1[7]$$

(b) $$\nabla_{W_2[k]} J_- = \frac{1}{4} \left(\sigma(W_1[7]^T W_2[k]) - 1\right) W_1[7]$$

(c) $$\nabla_{W_2[k]} J_- = \frac{1}{4} \left(\sigma(W_1[7]^T W_2[k])\right) W_1[7]$$

- ○ (a)
- ○ (b)
- ◉ (c)

Any question ?

This content is neither created nor endorsed by Google.

Google Forms